Which has more?

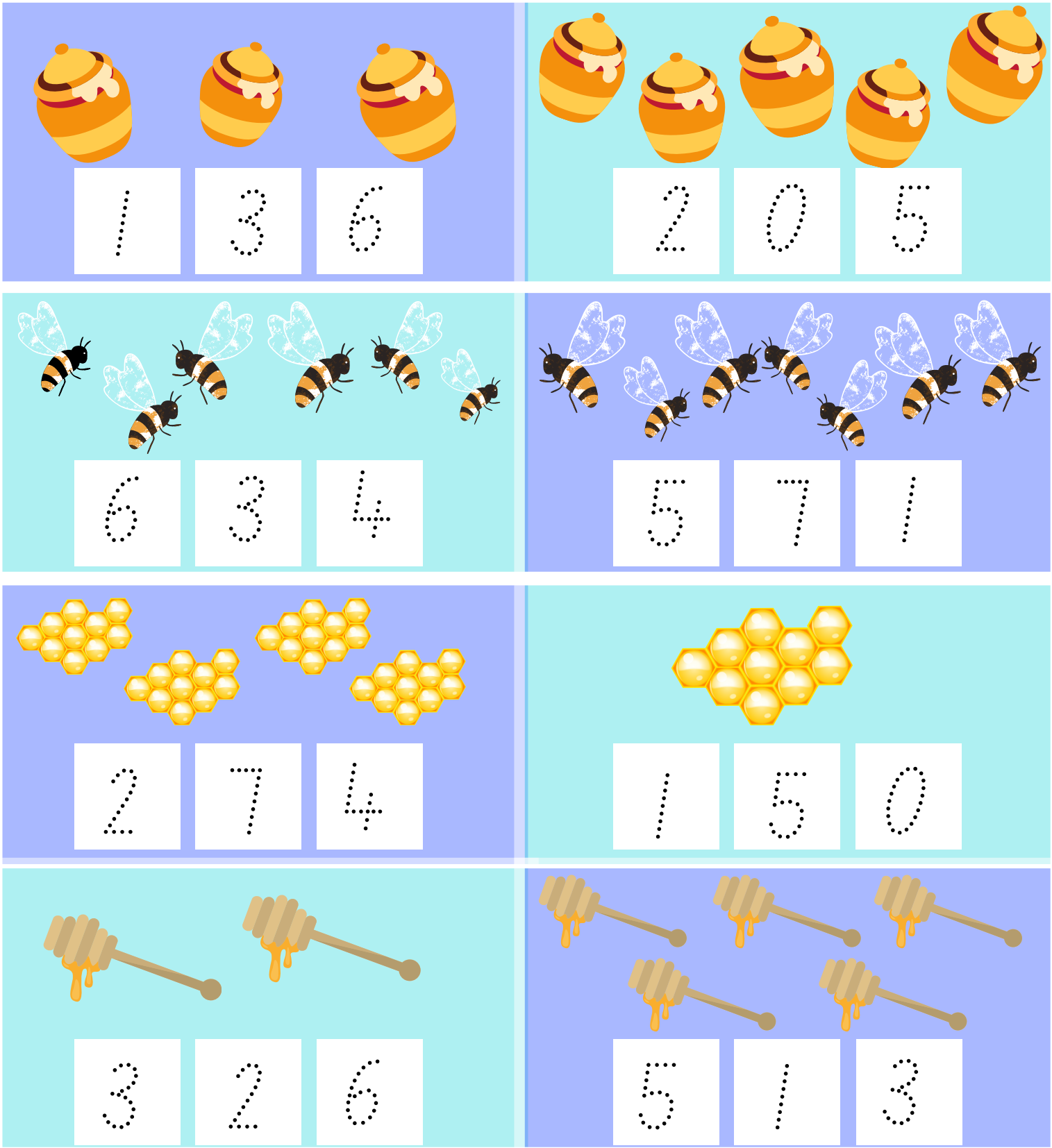

Trace the correct number for each item. Circle the box that has more!

DailiesPods